Grade: Kindergarten K2 / Age 4-5

Page 1-2 Name:

Write the numbers before/after the numbers into the boxes.

1 [ ] ← [ ] → [13] → [ ]

2 [ ] ← [26] → [ ] → [ ]

3 [ ] ← [ ] → [7] → [ ]

Complete the missing "number" or "+" / "–" from the equation:

4 9 + 17 = [ ]

5 13 [ ] 2 = 15

6 11 + 3 – 7 = [ ]

7 15 – 6 – [ ] = 4

How long is the pencil in cm?

8 _____

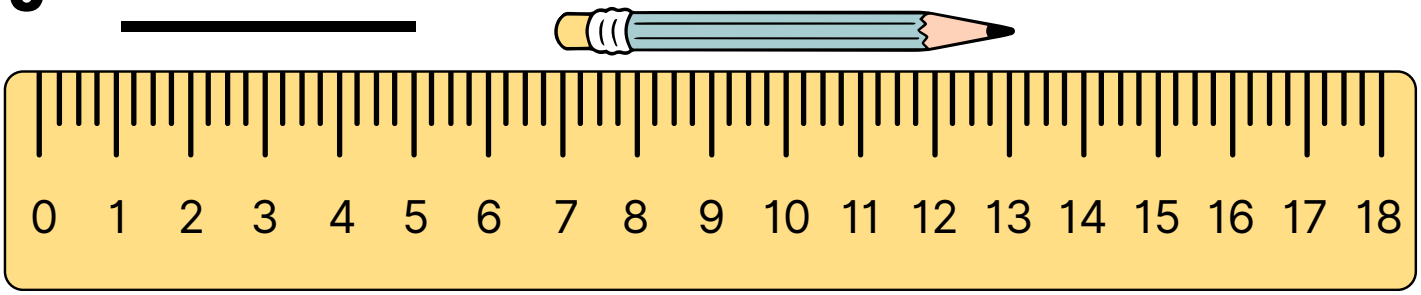

What's the time shown on the analog clocks:

9

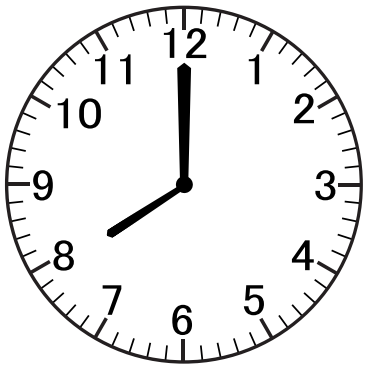

:

10

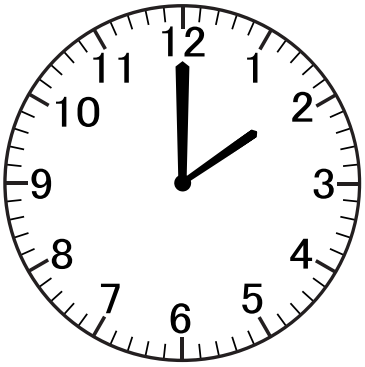

:

How many triangles in below?

11

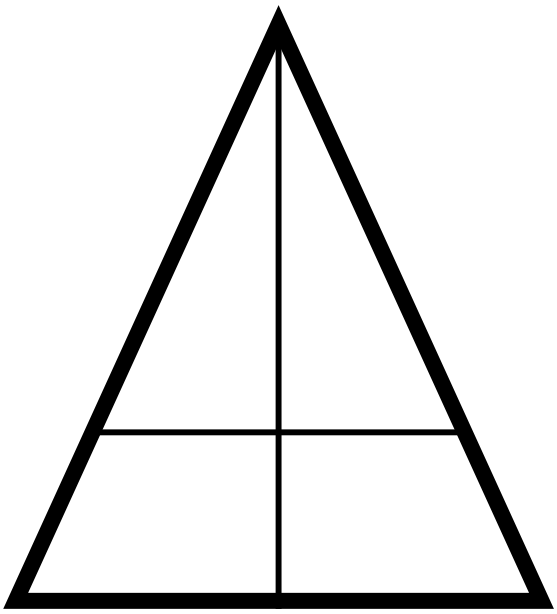

How many cubes there are in the Cube Groups below?

12 _____

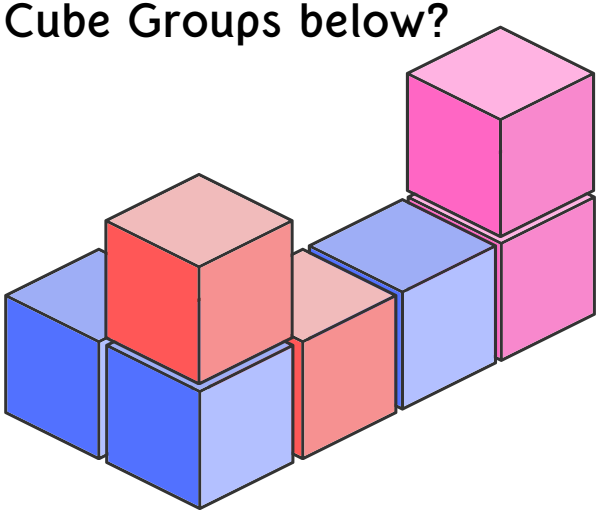