ASIA-PACIFIC CHILDREN AND YOUTH TALENT ASSOCIATION
亞太兒童及青少年優才協會

Grade: Kindergarten K3 / Age 5-6

Page 1-2 Name:

Write the numbers before/after the numbers into the boxes.

1 [ ] ← [ ] → **46** → [ ]

2 [ ] ← **35** → [ ] → [ ]

3 [ ] ← [ ] → **52** → [ ]

Complete the missing "number" or "+" / "−" from the equation:

4 **35 − 19 = □**

5 **20 □ 13 = 33**

6 **18 + 23 − 9 = □**

7 **20 − 8 − □ = 4**

What's the time shown on the analog clocks:

8

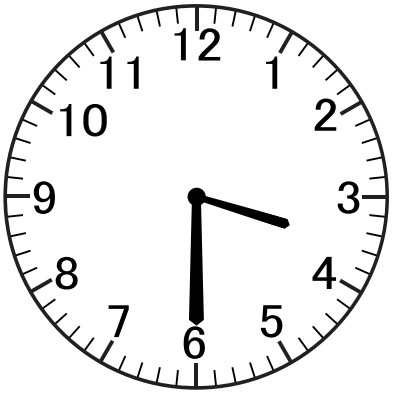

[:]

9

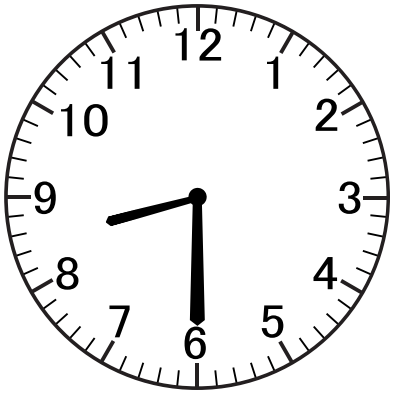

[:]

How many triangles in below?

10

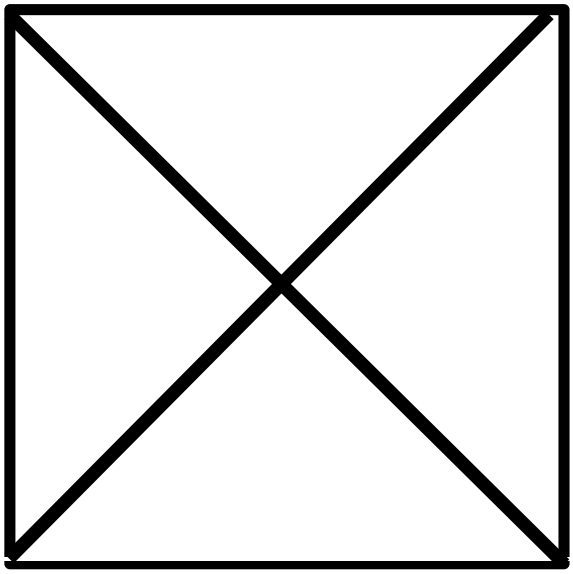

Find the rule and fill in the blanks

11 1 , 13 , 135 , ☐ , 13579

12 1 , 2 , 4 , 7 , ☐ , 16 , 22